Pešiak

Najlepšie branie.

Biely na ťahu: Ktorého pešiaka je lepšie zobrať?

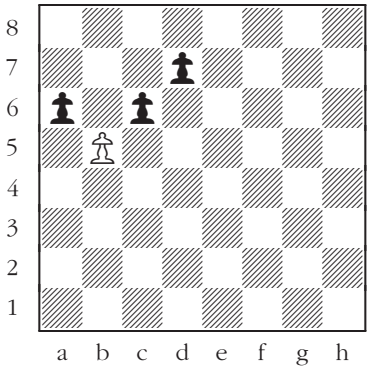

283

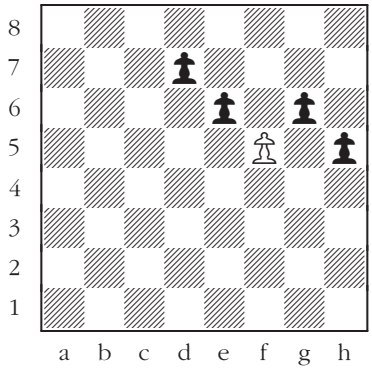

284

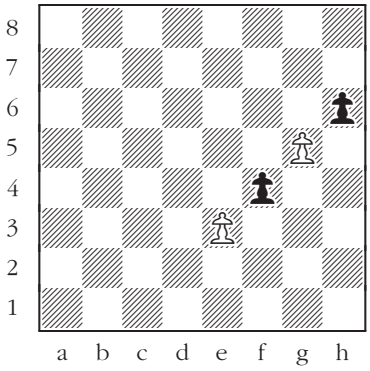

285

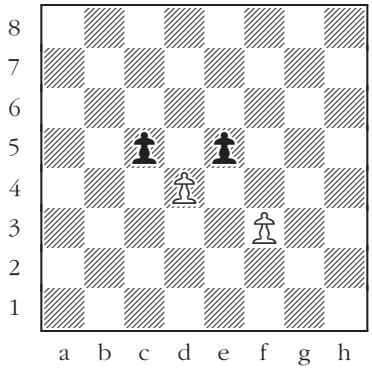

286

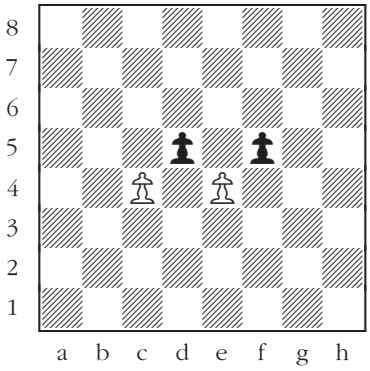

287

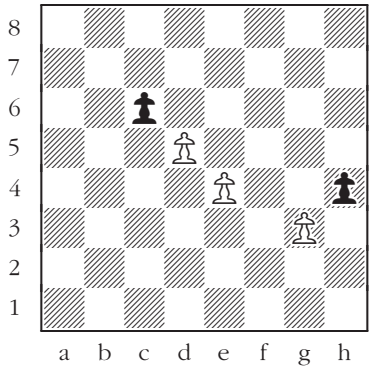

288

Pešiak

Obmedzenie pohybu

Čierny na ťahu: Nájdi najlepšiu možnosť.

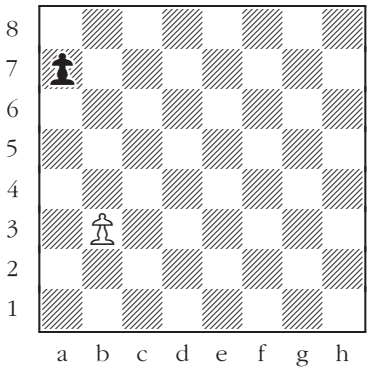

289

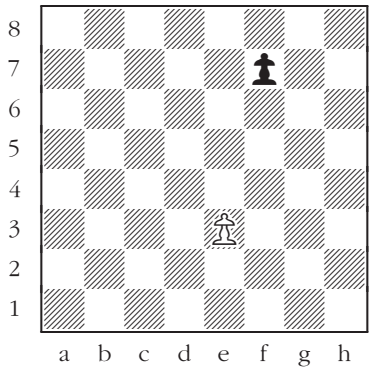

290

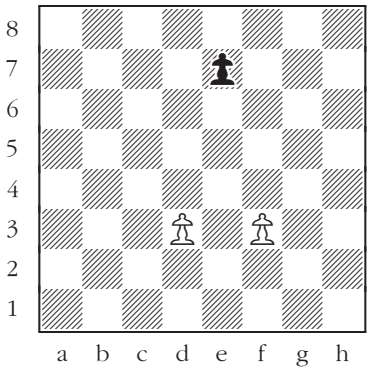

291

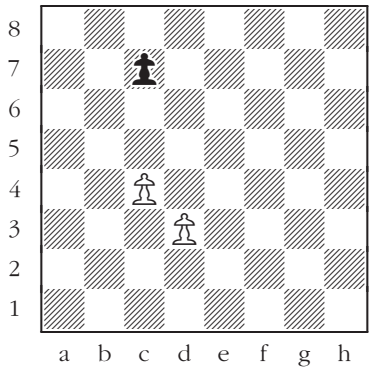

292

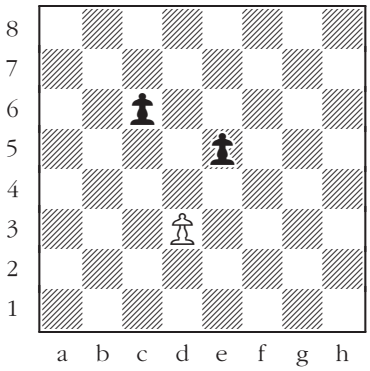

293

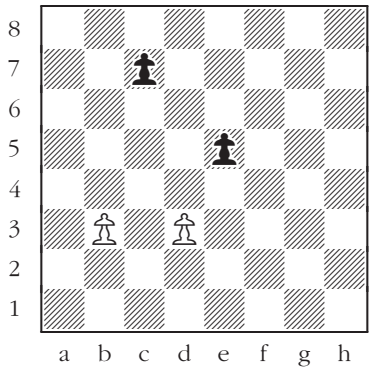

294