1

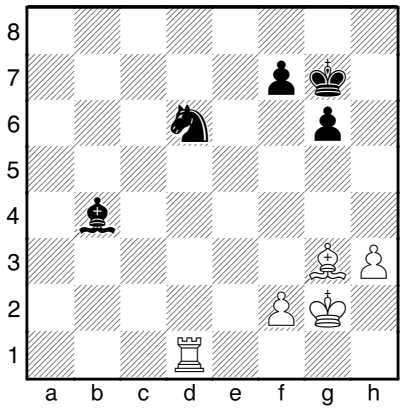

○

2

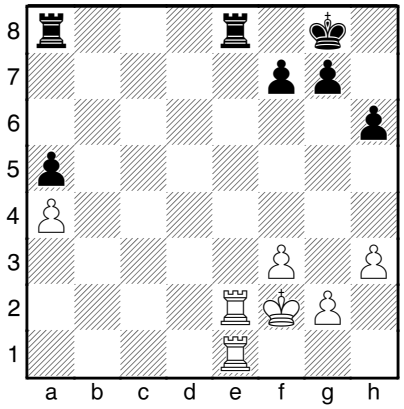

○

3

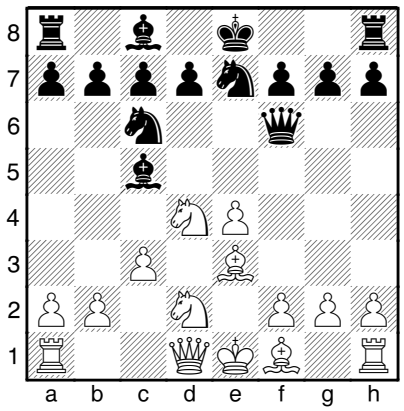

●

4

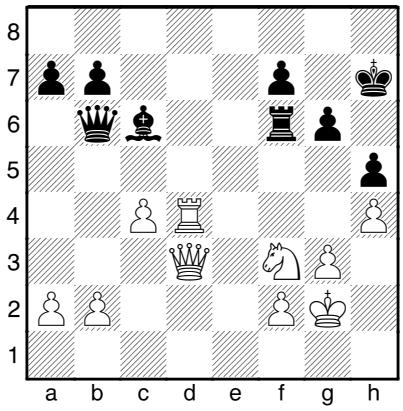

●

5

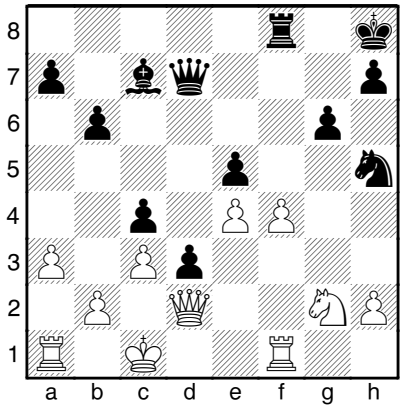

●

6

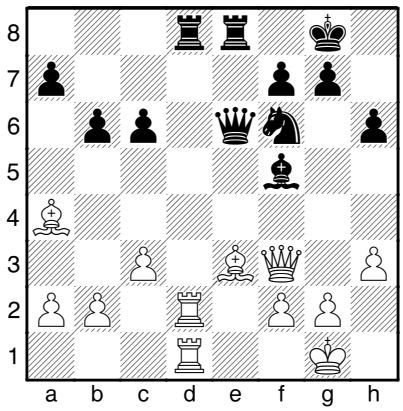

○

7

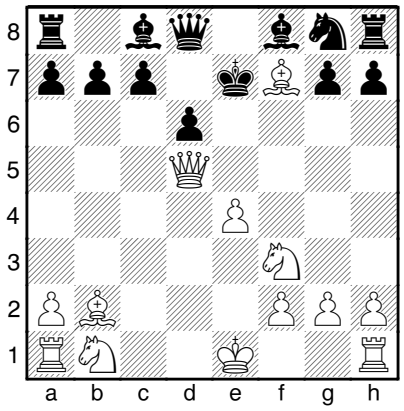

8

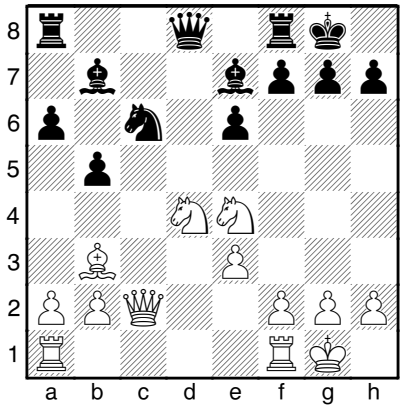

9

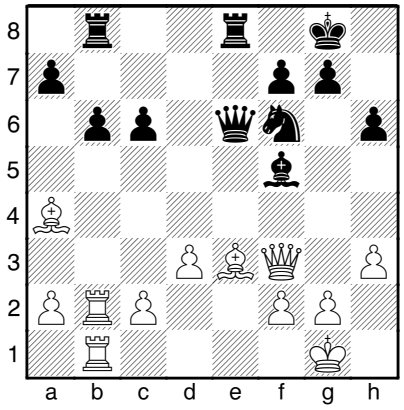

10

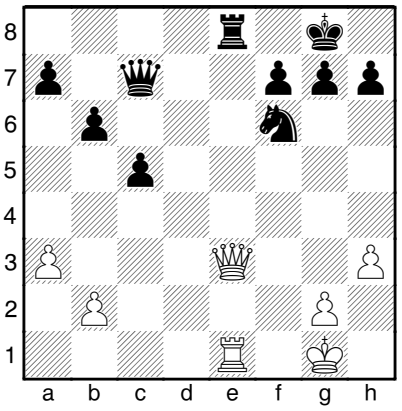

11

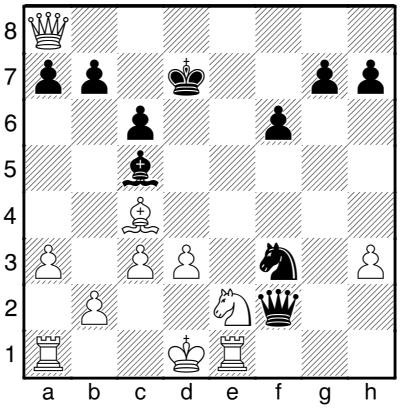

12

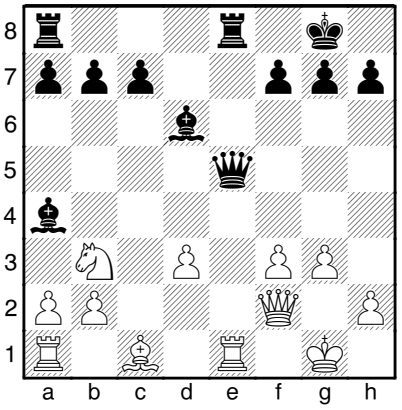

13 **C45**

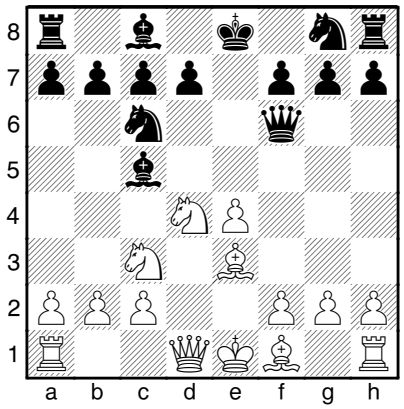

Škótska hra

1.e4 e5 2.Jf3 Jc6 3.d4 exd4 4.Jxd4 Sc5 5.Se3 Df6 6.Jc3 Diagram

Čierny na ťahu získa materiál. Ako?